Area and Perimeter Mixed Questions

1.

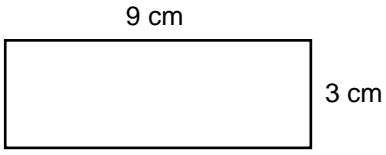

Calculate the area. 27 cm²

2.

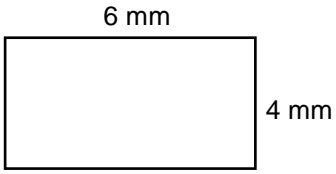

Calculate the perimeter. 20 mm

3.

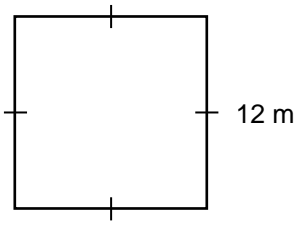

Calculate the area. 144 m²

4.

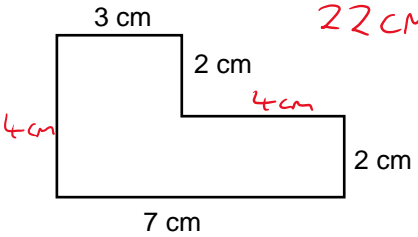

Calculate the perimeter. 22 cm

5.

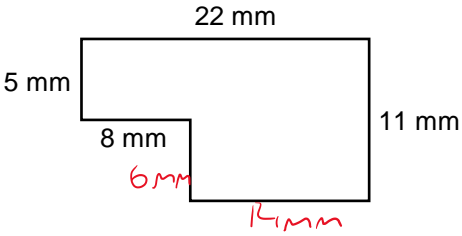

Calculate the area. 194 mm²

6.

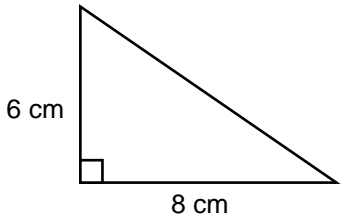

Calculate the area. 24 cm²

7.

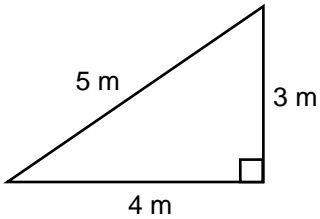

Calculate the perimeter. 12 m

8.

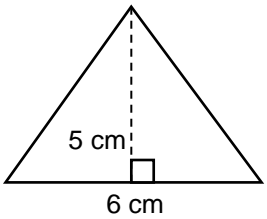

Calculate the area. 15 cm²

9.

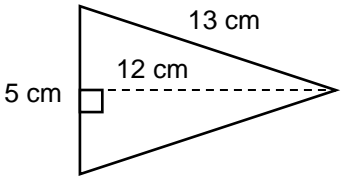

Calculate the area. 30 cm²

10.

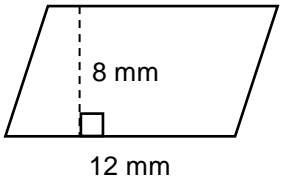

Calculate the area. 96 mm²

11.

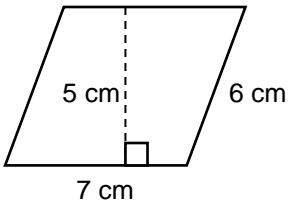

Calculate the area. 35 cm²

12.

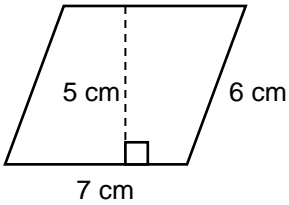

Calculate the perimeter. 26 cm

13.

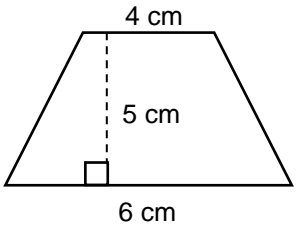

Calculate the area. 25 cm²

14.

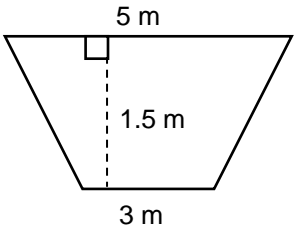

Calculate the area. 6 m²

15.

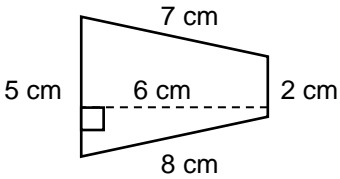

Calculate the perimeter. 22 cm

16.

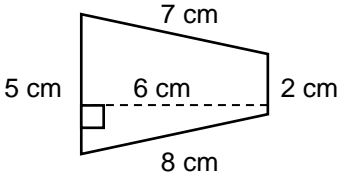

Calculate the area. 21 cm²

17.

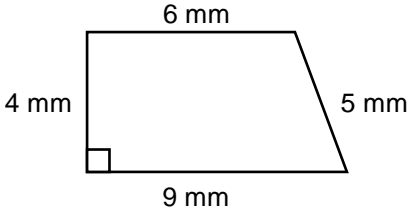

Calculate the area. 30 mm²

18.

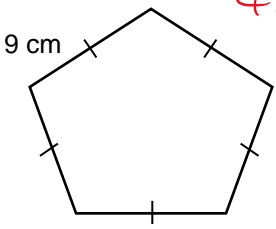

Calculate the perimeter. 45 cm