# Angles Cross-Number

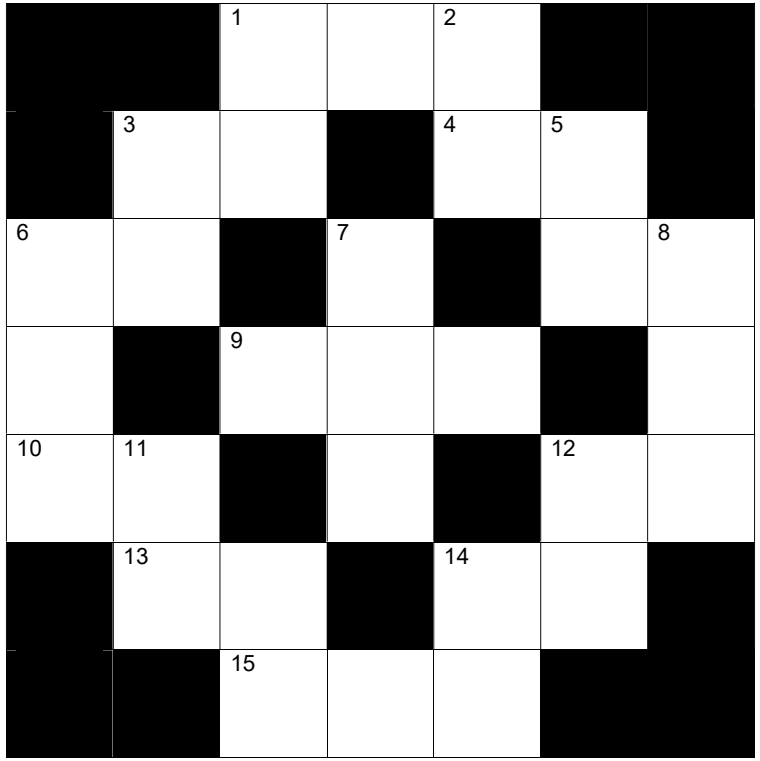


## Instructions

Use the clues inside this booklet to fill in the **across** and **down** numbers.

Only enter **one digit** per box.

You will need to know:

- How many degrees are around a point;
- How many degrees are on a straight line;
- How many degrees are in a triangle;
- Types of triangles and notation; and
- Properties of vertically opposite angles.

None of the diagrams are drawn accurately.

# Across Clues

1

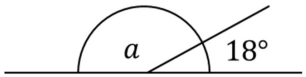


10

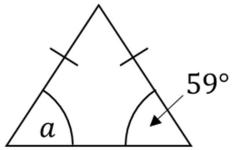


3

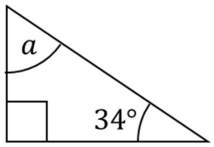


12

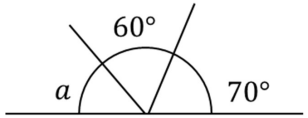


4

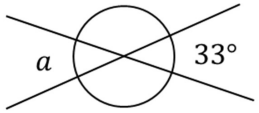


13

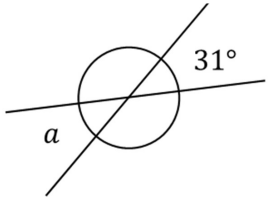


6

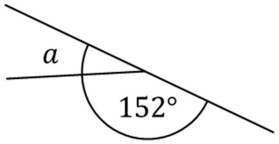


14

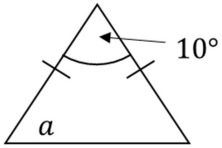


9

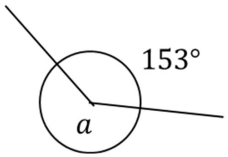


15

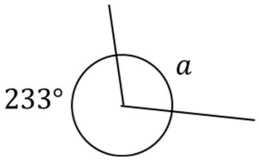


# Down Clues

1

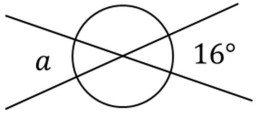


7

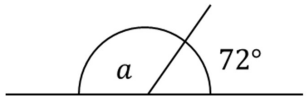


2

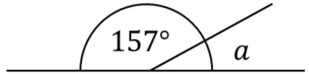


8

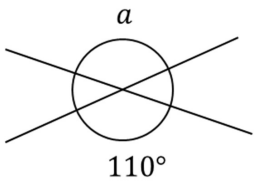


3

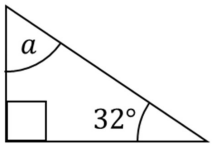


11

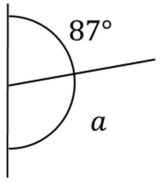


5

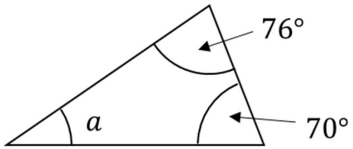


12

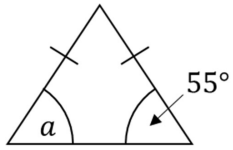


6

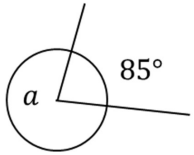


14 You should already have this answer!